Name: _____

COMMON CORE | K.CC.3

Count Up To 10

1

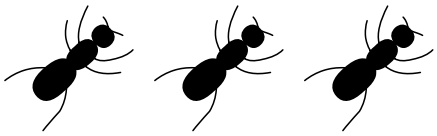

2

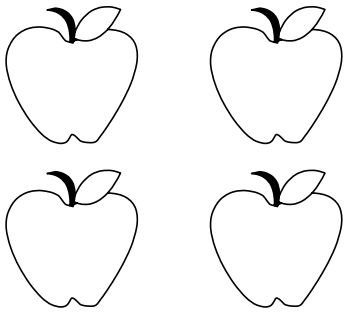

3

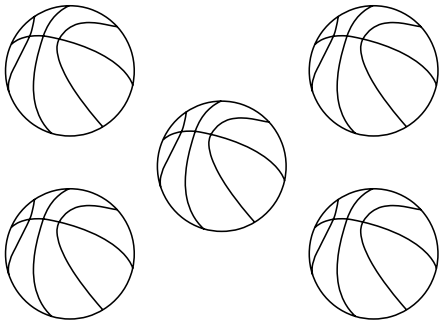

4

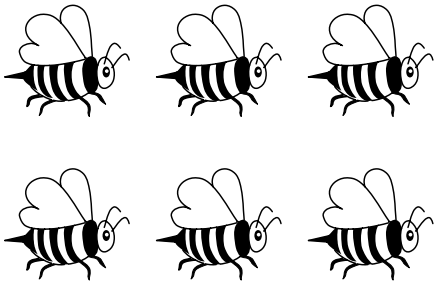

5

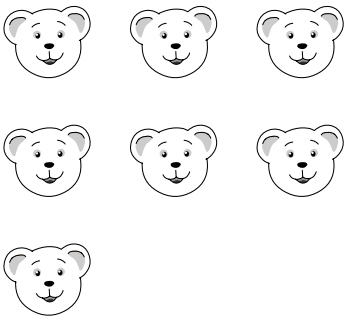

6

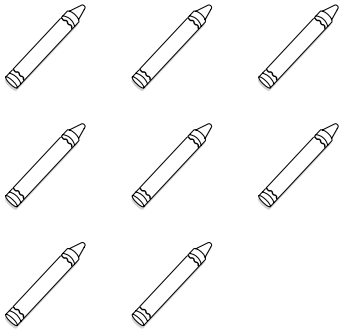

7

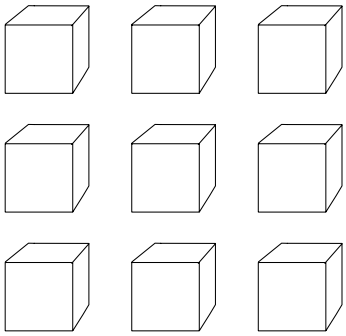

8

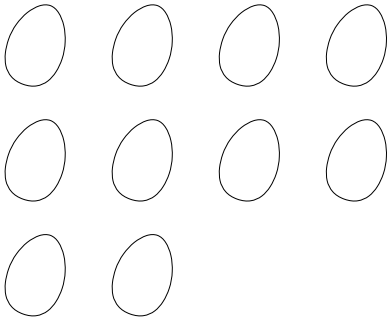

1 2 3 4 5 6 7 8 9 10 11 12 13 14 15 16 17 18 19 20

Count the number of objects in each box, then write the number.