Name: _____

COMMON CORE | K.OA.1

Add Within 10

1

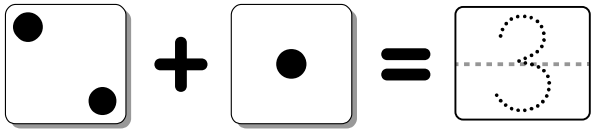

2

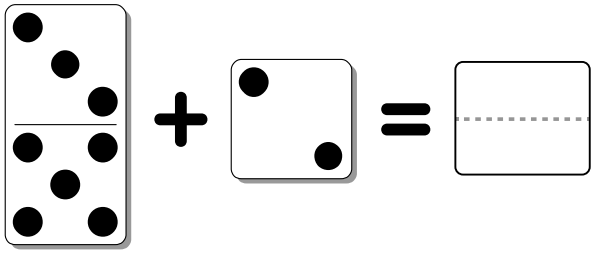

3

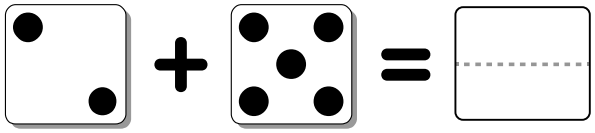

4

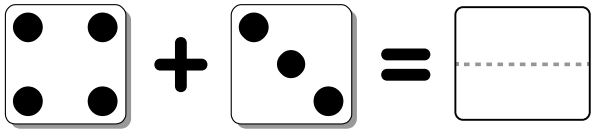

5

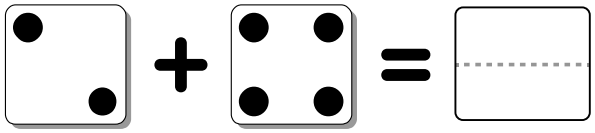

6

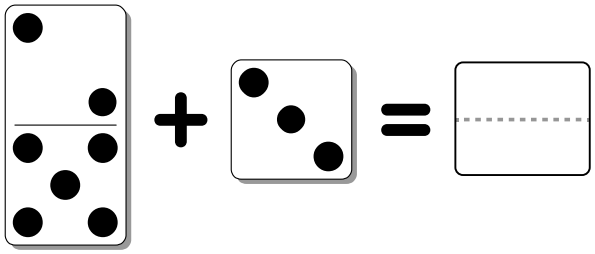

7

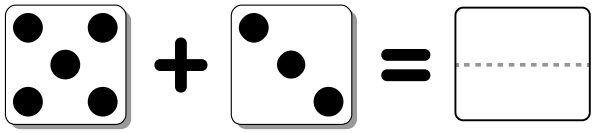

8

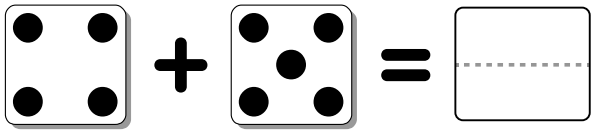

1	2	3	4	5	6	7	8	9	10

Look at the objects in each set, then add the objects and write the answer in the space provided.